Mgr. J. Zvolenský, Základná škola Skýcov
https://ucimsadoma.weblahko.sk/

Príklady na stavby z kociek – 2. časť

Dopíš počty kociek do plánu

1.

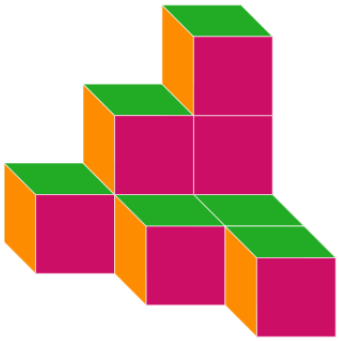

obr.1

2.

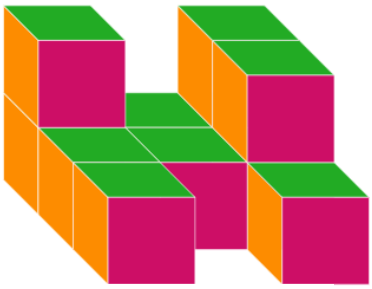

obr.2

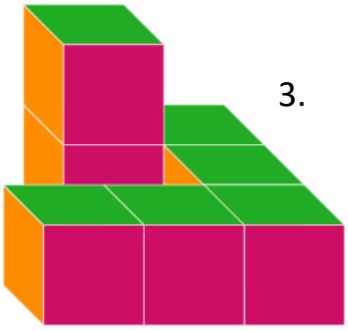

3.

obr.3

4.

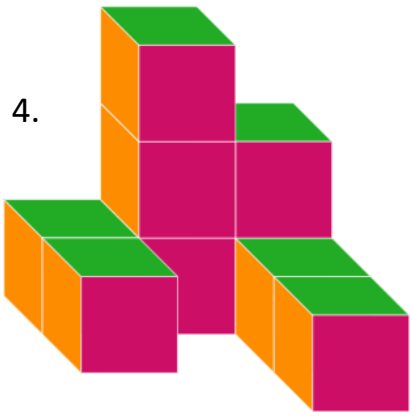

obr.4

5.

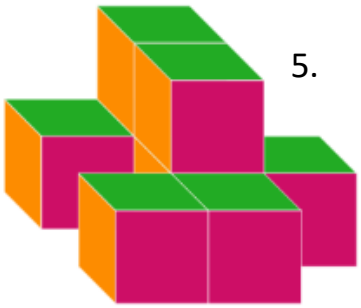

obr.5

6.

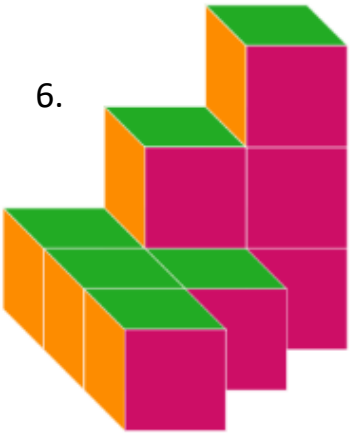

obr.6

7.

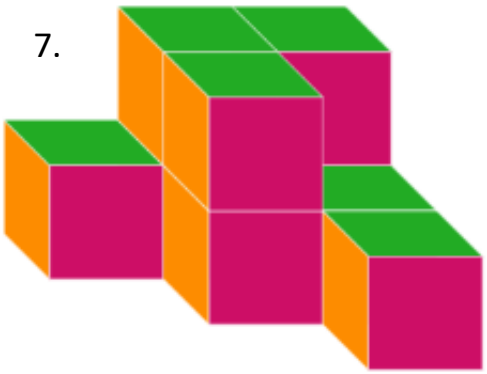

obr.7

8.

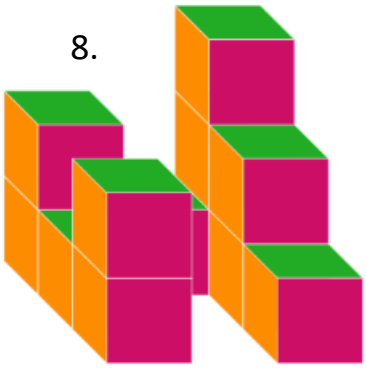

obr.8

9.

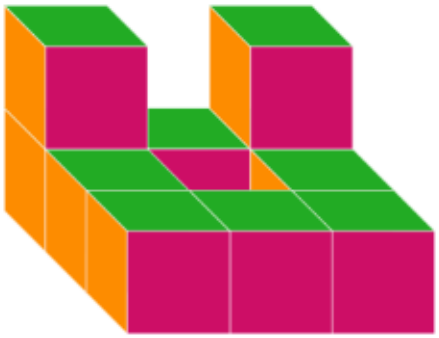

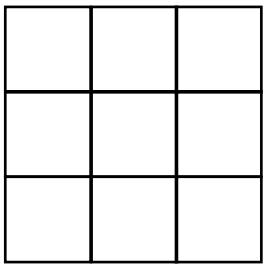

obr.9

10.

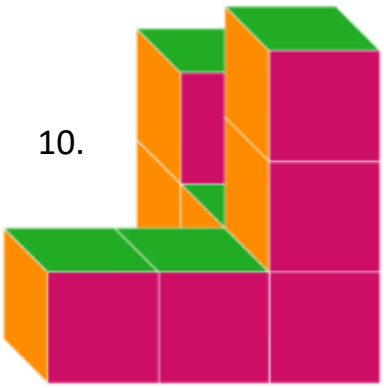

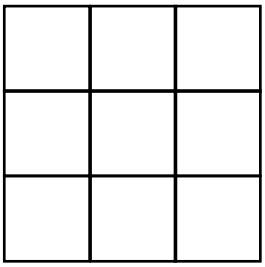

obr.10

11.

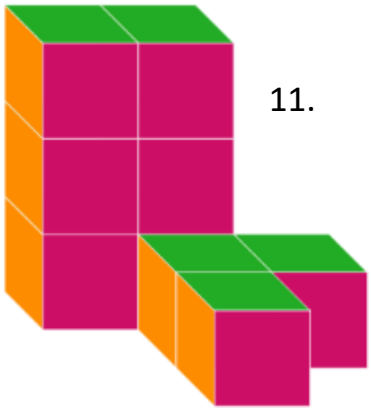

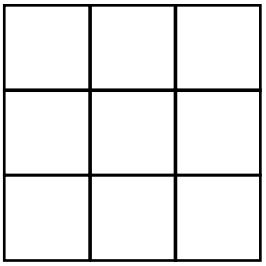

obr.11

12.

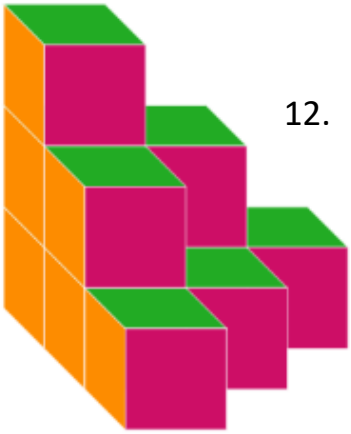

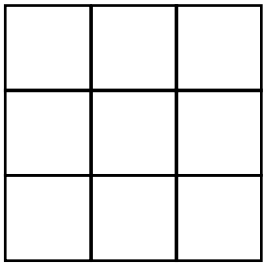

obr.12

Mgr. J. Zvolenský, Základná škola Skýcov
https://ucimsadoma.weblahko.sk/

Riešenie

obr.1

1	2	3
	1	1
		1

obr.2

2	1	2
1	1	2
1		1

obr.3

	2	1
		1
1	11	1

obr.4

1	3	2
1		1
		1

obr.5

1	2	
	2	1
1	11	

obr.6

1	2	3
1	1	
1		

obr.7

1	2	2
	2	1
		1

obr.8

2	1	3
1		2
2		1

obr.9

2	1	2
1		1
1	11	1

obr.10

		2
		1
1	11	3

obr.11

3	3	
	1	1
	11	

obr.12

3	2	1
2	1	
1		